1) 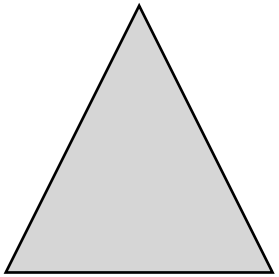	2) 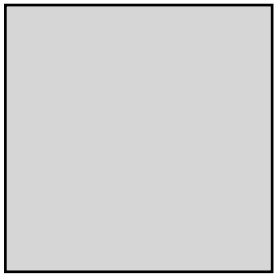	3) 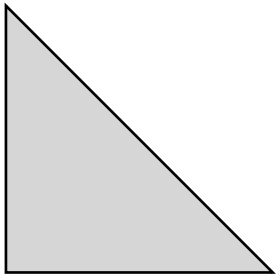
4) 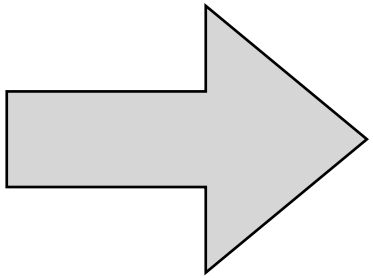	5) 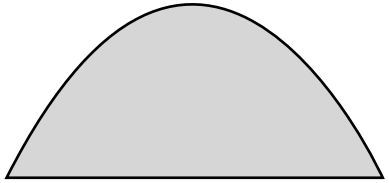	6) 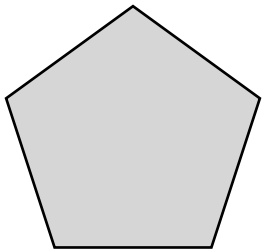
7) 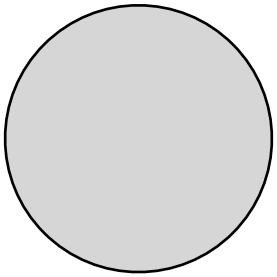	8) 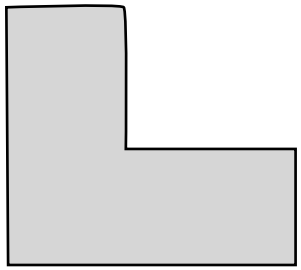	9) 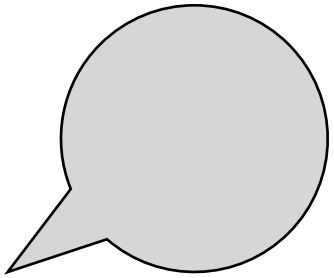
10) 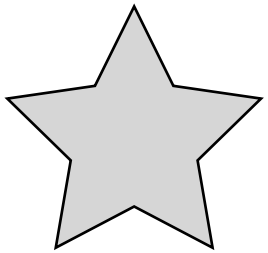	11) 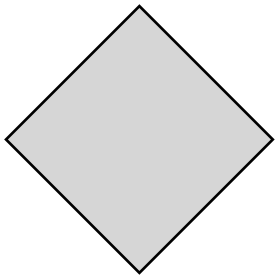	12) 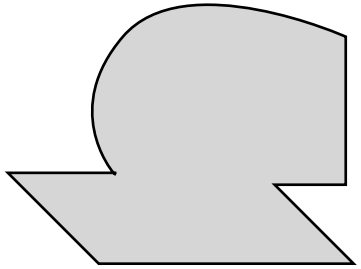

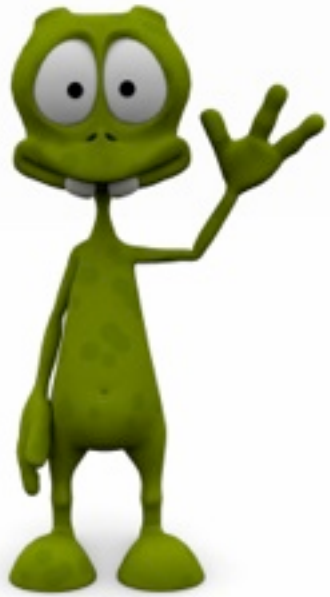

Can you find any right angles INSIDE these shapes?

If a shape has a right angle inside it, tick it.

If it doesn't, put a cross.

© Teaching Ideas www.teachingideas.co.uk Photos: © ThinkStock